[redacted]

Určete, kolik procent znázorňuje vybarvená plocha geometrických útvarů:

A)

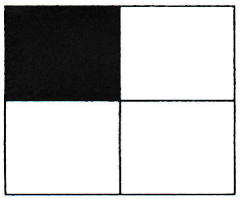

%

B)

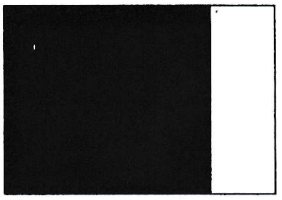

%

C)

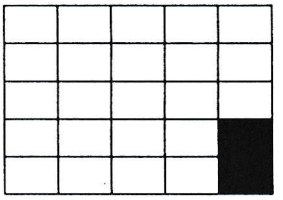

%

D)

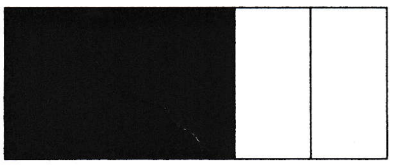

%

E)

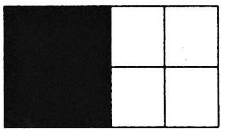

%

F)

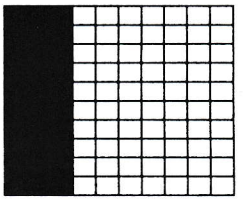

%

G)

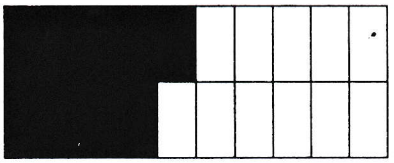

%

H)

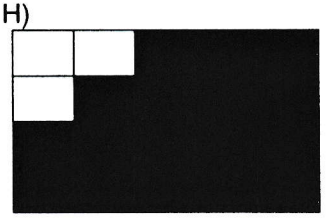

%

I)

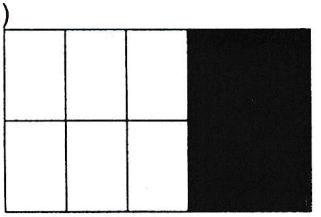

%

J)

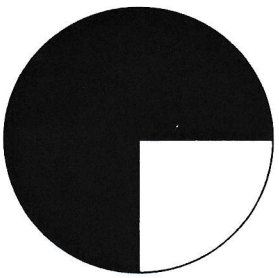

%

K)

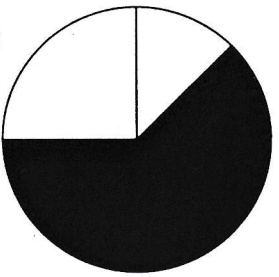

%

L)

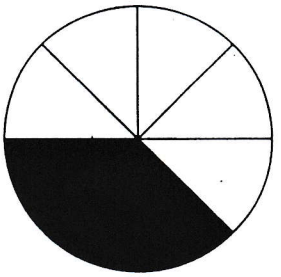

%

M)

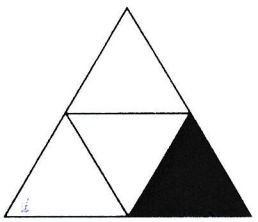

%

N)

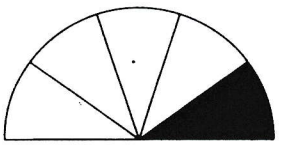

%

O)

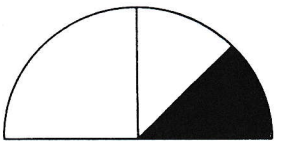

%